Compass Directions

		Staff room 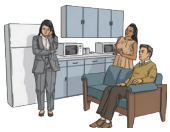			Dinner hall 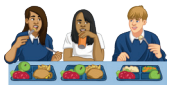	
Main hall 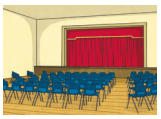		Class 1 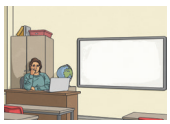		Bottom playground 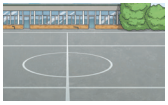		
	Head teacher's office 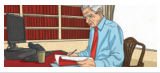		Music room 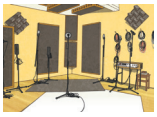			Library 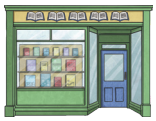
Office 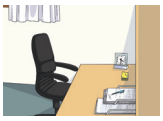		Class 5 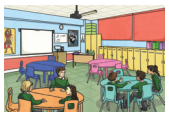		Art room 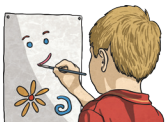		
	Field 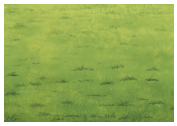		Class 3 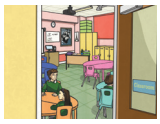		Sports hall 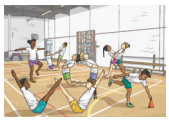	
Class 2 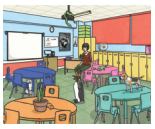		Printer room 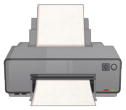				Class 6 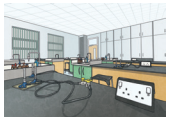
Top playground 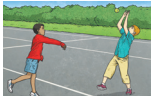		Deputy head teacher's office 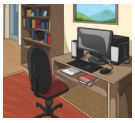	Start		Class 4 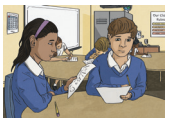	

Compass directions: The School

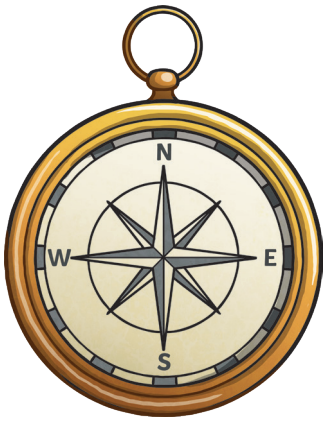

1. From the start, go north 2 squares. Where are you now?
2. Go east 2 squares. Where are you now?
3. Go south 2 squares. Where are you now?
4. Go west 5 squares. Where are you now?
5. Go north 5 squares. Where are you now?
6. Start at the Art room. How do you get to the Bottom playground?
7. Give directions from the Staff room to the Printer room.

Compass Directions

		Staff room 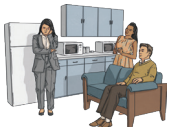			Dinner hall 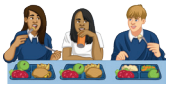	
Main hall 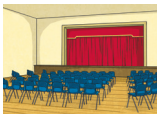		Class 1 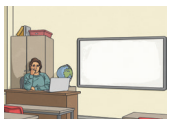		Bottom Playground 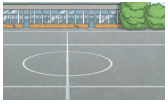		
	Head teacher's office 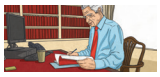		Music room 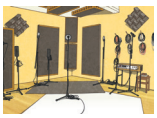			Library 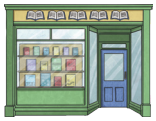
Office 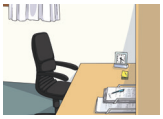		Class 5 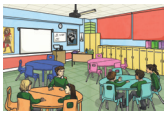		Art room 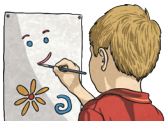		
	Field 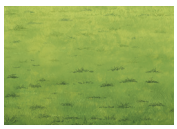		Class 3 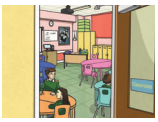		Sports hall 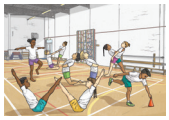	
Class 2 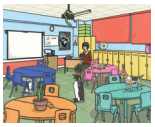		Printer room 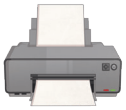				Class 6 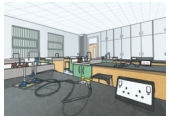
Top playground 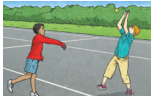		Deputy head teacher's office 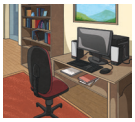	Start		Class 4 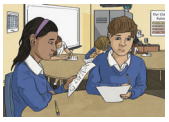	

Compass directions: The School

1. From the start, go north 4 squares. Where are you now?
2. Go north-east 1 square. Where are you now?
3. Go south 2 squares. Where are you now?
4. Go south-east 1 square. Where are you now?
5. Go west 4 squares. Where are you now?
6. Start at the Art room. How do you get to the Music room?
7. Direct someone from Class 2 to the Bottom playground.
8.

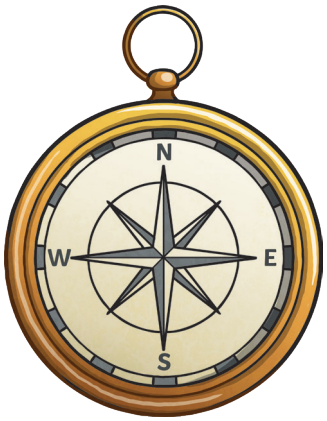

Write directions from somewhere on the map to another place.

Compass Directions

		Staff room 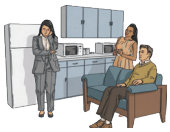			Dinner hall 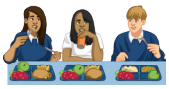	
Main hall 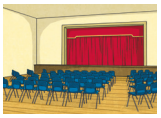		Class 1 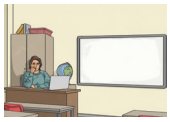		Bottom playground 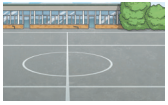		
	Head teacher's office 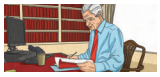		Music room 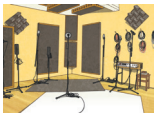			Library 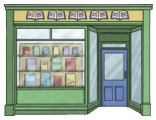
Office 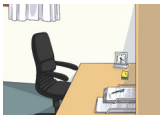		Class 5 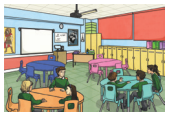		Art room 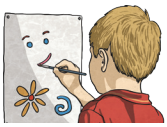		
	Field 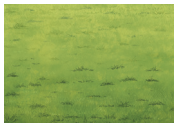		Class 3 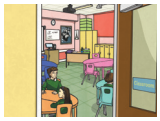		Sports hall 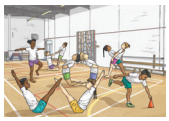	
Class 2 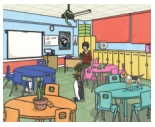		Printer room 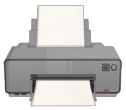				Class 6 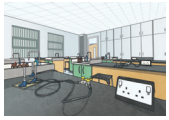
Top playground 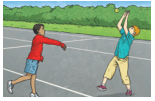		Deputy head teacher's office 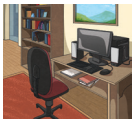	Start		Class 4 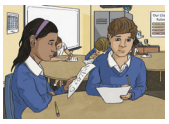	

Compass directions: The School

1. From the start, go north 4 squares and 3 squares east. Where are you now?
2. Go south-west 4 squares and west 2 squares. Where are you now?
3. Go north-east 2 squares and north 1 square. Where are you now?
4. Go north-west 1 square and north-east 1 square. Where are you now?
5. Go south-east 2 squares and south-west 2 squares. Where are you now?
6. Start at the Deputy Head teacher's office. How do you get to the Library?
7. Give directions from the Main hall to Class 3.
8.

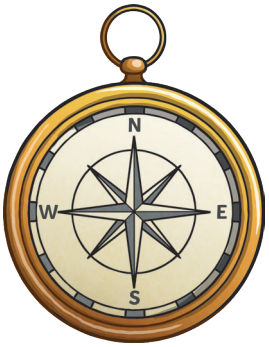

Write directions from somewhere on the map to another place.

Compass Directions - Answers

1. From the start, go north 2 squares. Where are you now? **Class 3**
2. Go east 2 squares. Where are you now? **Sports hall**
3. Go south 2 squares. Where are you now? **Class 4**
4. Go west 5 squares. Where are you now? **Top playground**
5. Go north 5 squares. Where are you now? **Main hall**
6. Start at the Art room. How do you get to the Bottom playground? **Go north 2 squares.**
7. Give directions from the Staff room to the Printer room. **Go south 5 squares.**

Compass Directions - Answers

1. From the start, go north 4 squares. Where are you now? **Music room**
2. Go north-east 1 square. Where are you now? **Bottom playground**
3. Go south 2 squares. Where are you now? **Art room**
4. Go south-east 1 square. Where are you now? **Sports hall**
5. Go west 4 squares. Where are you now? **Field**
6. Start at the Art room. How do you get to the Music room? **Go north-west 1 square.**
7. Direct someone from Class 2 to the Bottom playground. **Go north-east 4 squares.**
8. Write directions from somewhere on the map to another place. **Pupil's own response, such as; Start at the Printer room and go north-west 2 squares to the Office.**

Compass Directions - Answers

1. From the start, go north 4 squares and 3 squares east. Where are you now? **Library**
2. Go south-west 4 squares and west 2 squares. Where are you now? **Top playground**
3. Go north-east 2 squares and north 1 square. Where are you now? **Class 5**
4. Go north-west 1 square and north-east 1 square. Where are you now? **Class 1**
5. Go south-east 2 squares and south-west 2 squares. Where are you now? **Printer room**
6. Start at the Deputy Head teacher's office. How do you get to the Library? **Go north-east 4 squares.**
7. Give directions from the Main hall to Class 3. **Go south-east 3 squares.**
8. Write directions from somewhere on the map to another place. **Pupil's own response, such as; Start at the Printer room, go north-west 2 squares and north-east 2 squares to Class 1.**